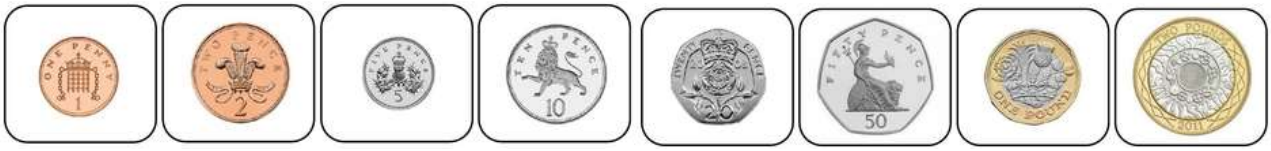

Write the value of each coin:

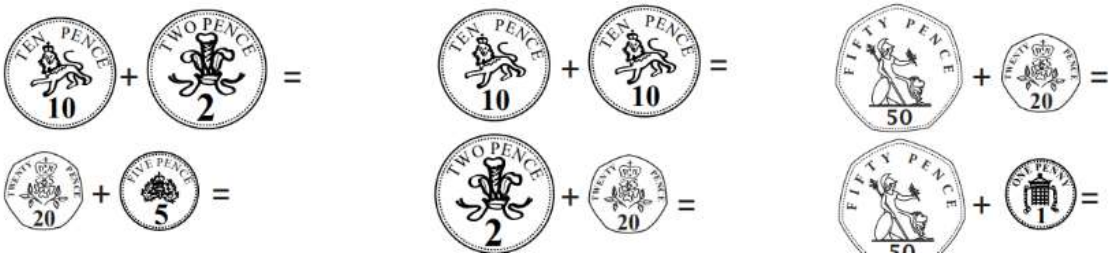

Write the total value of each group of coins:

Draw the coins needed to make the amounts:

8p	
12p	
19p	

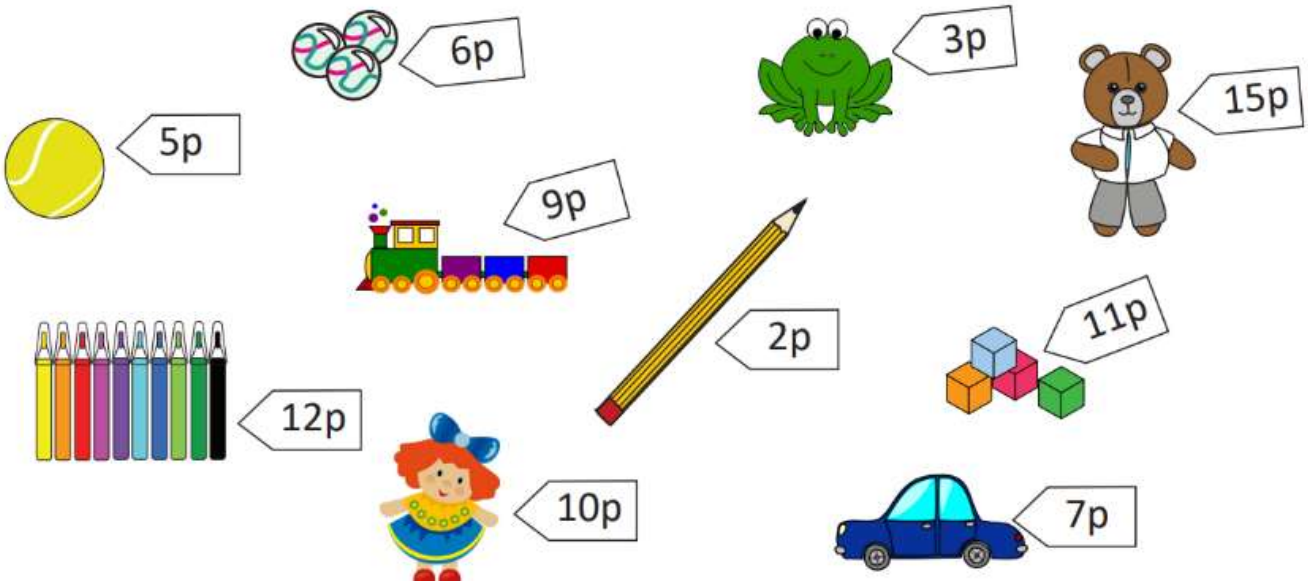

If you had 20p to spend in the toy shop, how much change would you get for each item? (Think of number bonds to 20!)

Find 3 toys that you could buy together with your 20p.